Ein Punktebild – viele Aufgaben

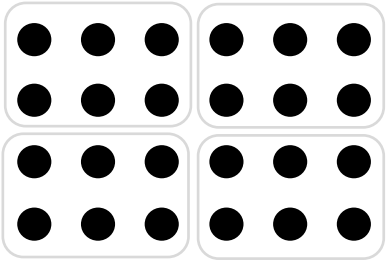

Welche Plus-, Minus-, Mal- und Geteiltaufgaben entdeckst du im Punktebild?
Zeichne ein und schreibe die passende Rechnung dazu.

24 : 6 = _____

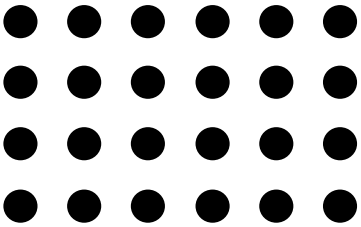

_____

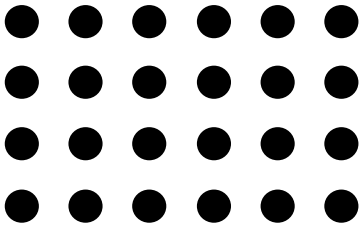

_____

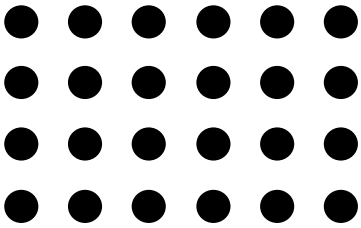

_____

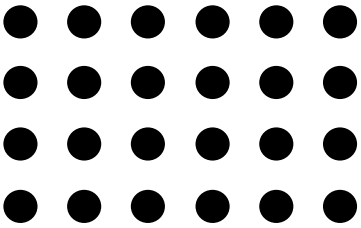

_____

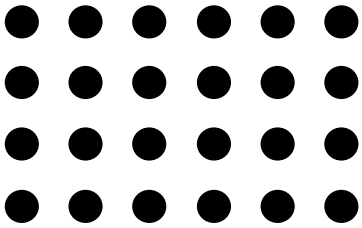

_____

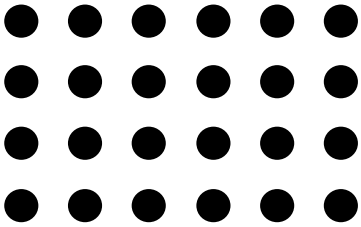

_____

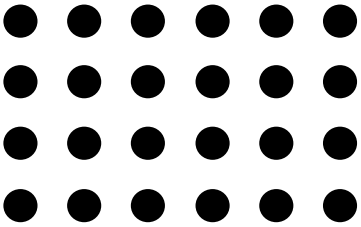

_____

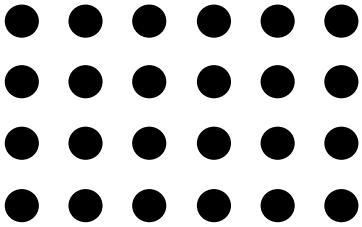

_____

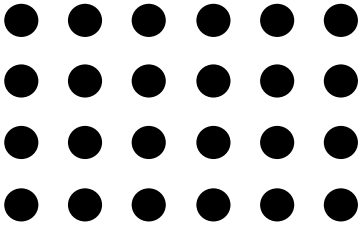

_____

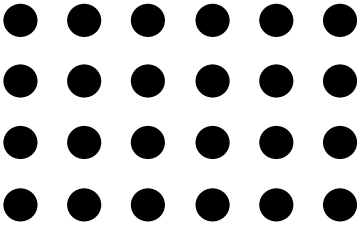

_____

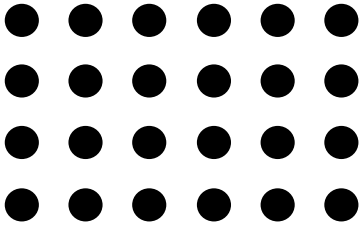

_____

Erfinde eigene Punktebilder und zeichne passende Rechnungen ein.